Asha Students Achievement Test 2017 – 18

Student Name		**Class**	**5**
School Name		**Date**	

1. Observe the pattern and complete the blanks:

118, 121, _____, _____, 130, ____, _____

2. Write the short form:

8000 + 600 + 0 + 8 = _____

3. Write in expanded form:

6073 = _____ + _____ + _____ + _____

4. Write the number name:

6840 _____

5. Use the numerals 5, 3, 9, 8 and from the greatest and smallest the 4-digit numbers. (Use the numbers once, no repetition)

Greatest number _____

Smallest number _____

6. Subtract and find the value: 5346 – 752

7. There are 48 students in each class. How many students are there in 7 classes?

8. $6 \overline{)\,7692}$

9. 260×58

10. Fill in the blanks:

i) 13 - ____ = 8

ii) 52 + _____ = 52

iii) 47 × ___ = 0

iv) 13 ÷ 13 = ____

v) 8 × _____ = 56

vi) 4 ÷ ___ = 4

11. Radhika was travelling to Kovilpatti in a train, she started at 6.00a.m. She gets down at 11.00 a.m. Find out the travel time.

12. Sum of two numbers is 12. Find the different ways of addition to get the sum 12.

_____ + _____ = **12**

_____ **+** _____ **= 12**

13.

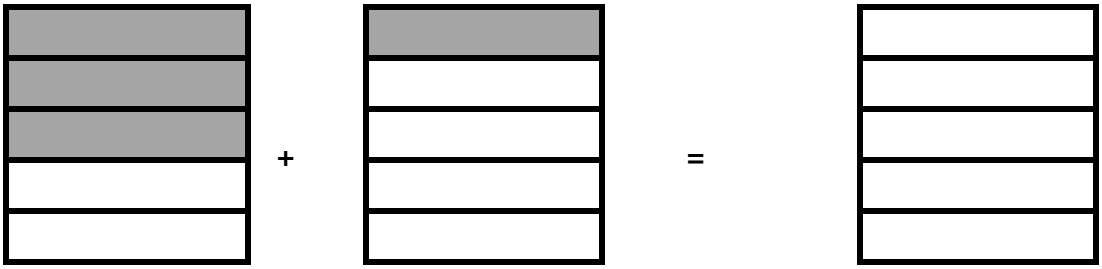

Write the fraction for the coloured part and add. Then shade the answer part.

_____ + _____ = _____

14. Fill in the blanks:

4500 ml = _____ l + _____ ml

175 Paise = _____ Rupee + _____ Paise

3 m 40 cm = _____ cm

15. Fill in the ☐ with appropriate numbers:

	T	H	T	O
	6	2	4	5
	1	☐	2	8
+	2	2	5	☐
	9	8	2	7

16.

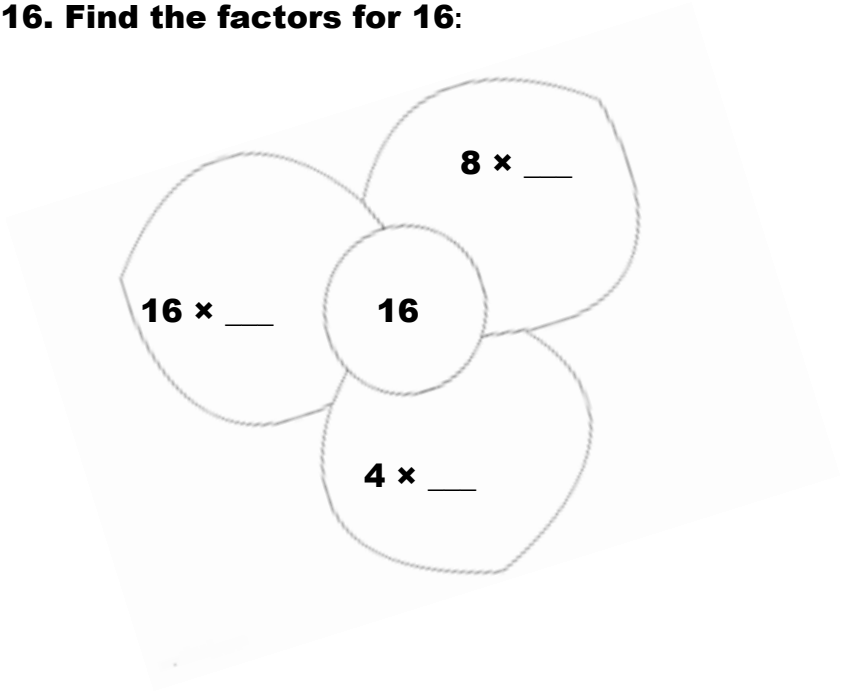

Find the factors for 16:

Factors for 16 are _____